Name_____ Date_____

Enharmonic Notes II

Complete these exercises.

1.

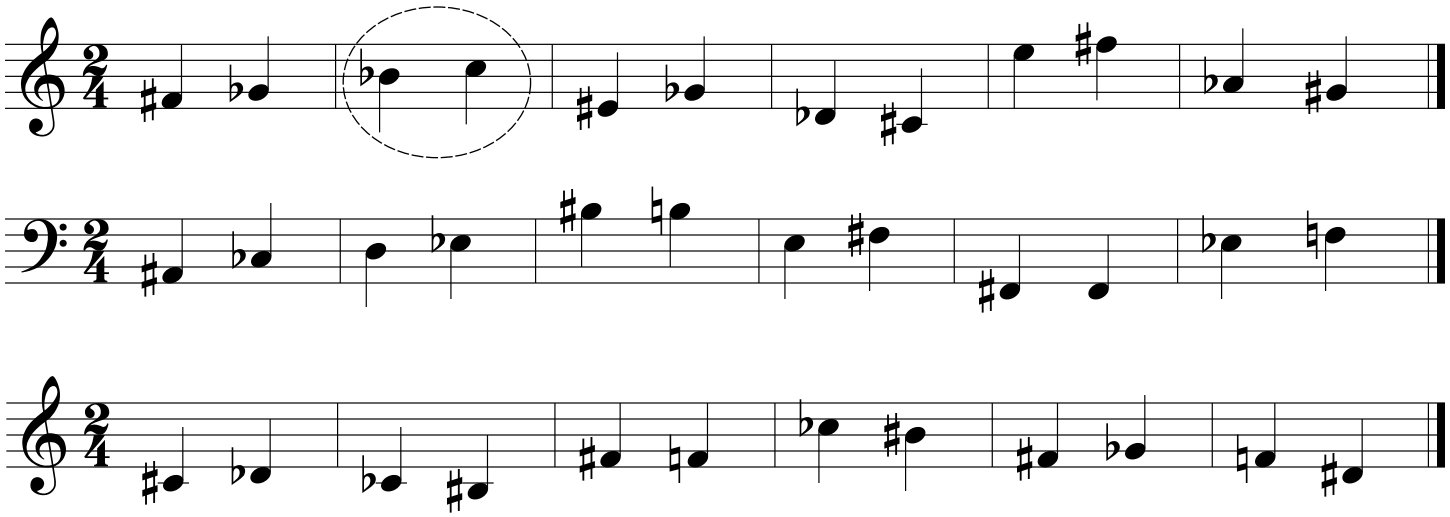

Circle the measures in which the notes are *not* enharmonically equivalent.

2. Identify these familiar songs.

Name of song _____

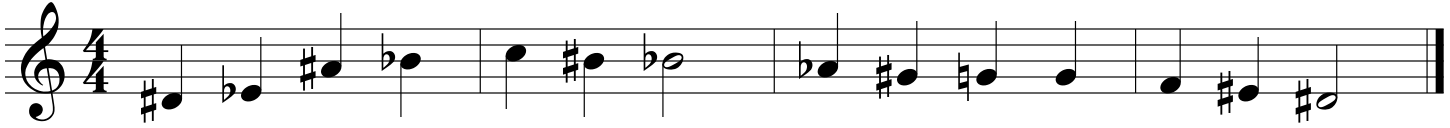

Name of song _____

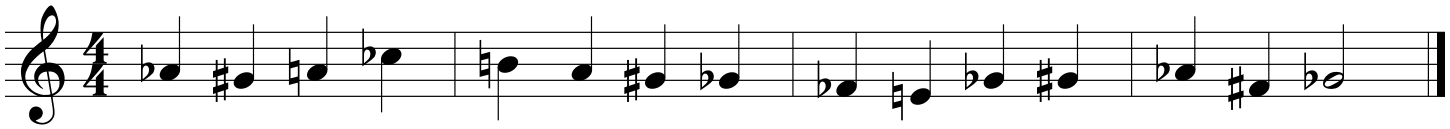

Name of song _____

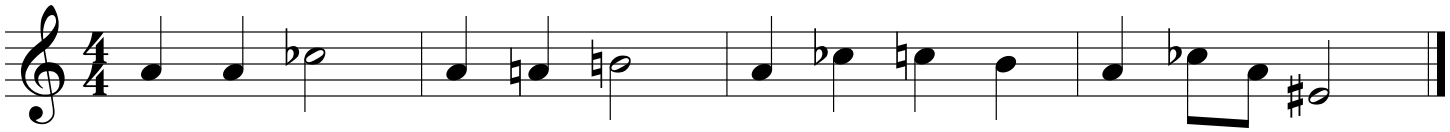

Name of song _____

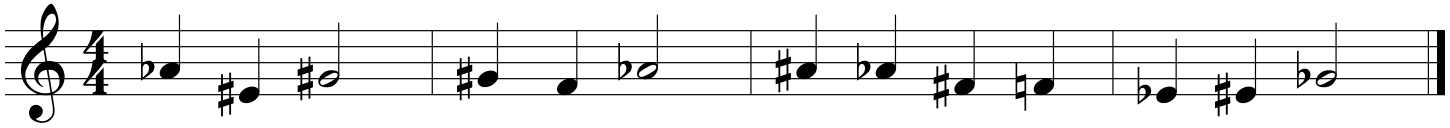

Finale® Worksheets, Copyright © 2009 by MakeMusic, Inc.
MakeMusic grants permission to duplicate this worksheet for non-profit, educational use only, provided each copy includes this copyright notice.
Copies may not be sold or included in any materials offered for sale to the general public.