Name_____ Date_____

Intervals I

In music, an **interval** is the distance between two notes.
A **melodic interval** is the distance between two notes shich are played one at a time.
A **harmonic interval** is the distance between two notes which are played at the same time.

Melodic Intervals

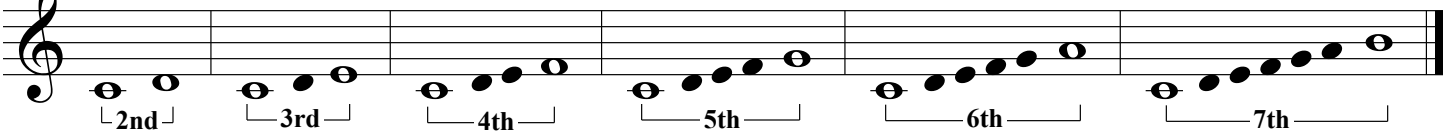

Harmonic Intervals

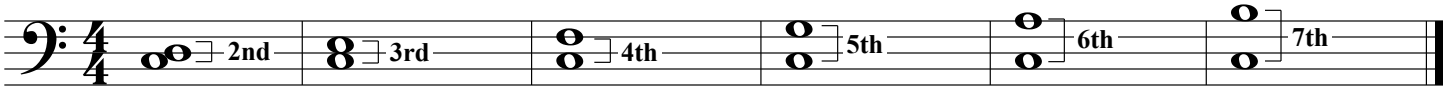

The interval between two identical notes is called a **unison**.

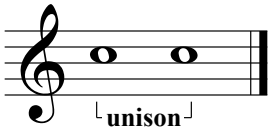

The interval of an eighth is called an **octave**.

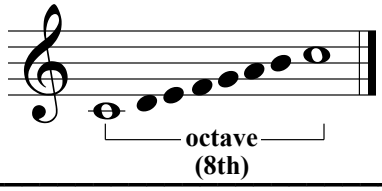

1.

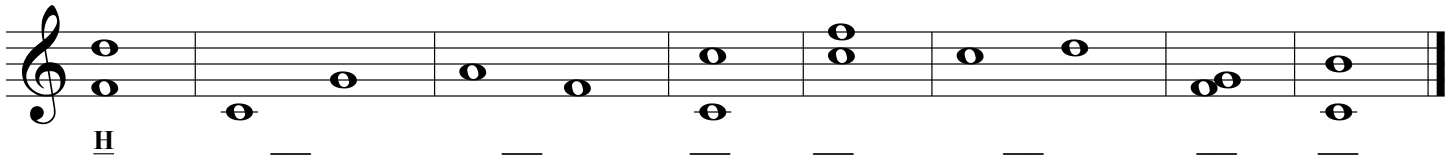

Identify the following intervals as melodic (M) or harmonic (H).

2.

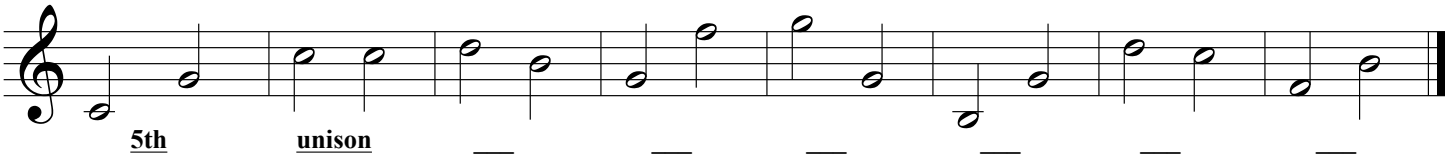

Name these melodic intervals.

3.

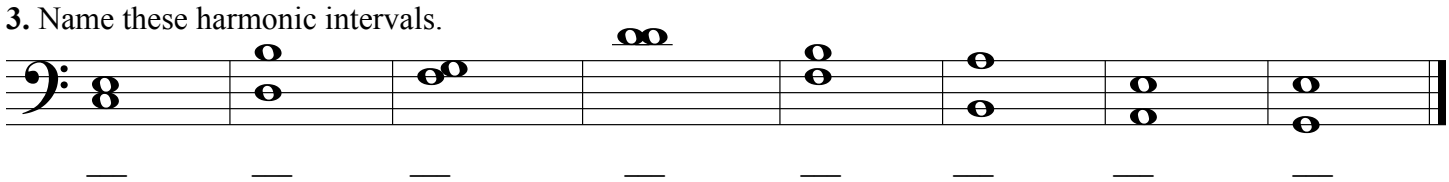

Name these harmonic intervals.

4.

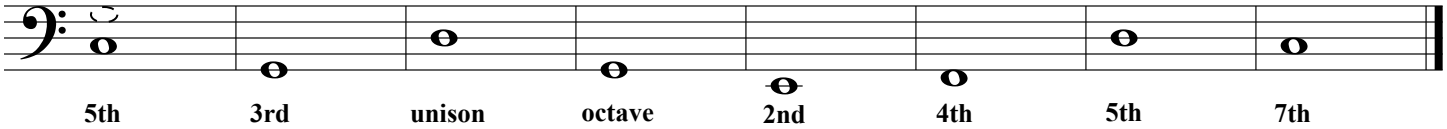

Write the indicated harmonic interval above the given note.

5.

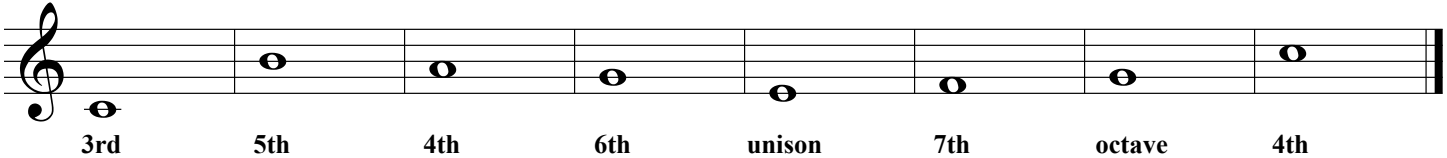

Write the indicated harmonic interval above the given note.

Finale® Worksheets, Copyright © 2009 by MakeMusic, Inc.
MakeMusic grants permission to duplicate this worksheet for non-profit, educational use only, provided each copy includes this copyright notice.
Copies may not be sold or included in any materials offered for sale to the general public.